小一

さんすうもんだい

10までのたしざん

がつ　　にち

なまえ

たしざんを しましょう。

1

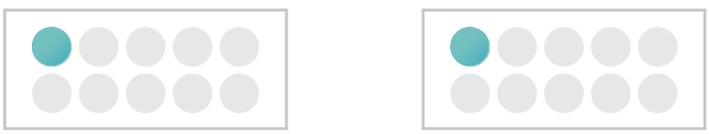

1 ＋ 1 ＝ こたえ 2

2

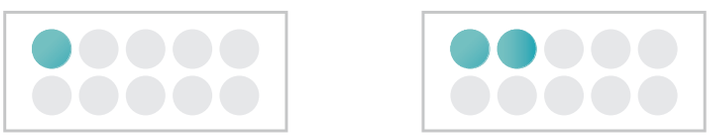

1 ＋ 2 ＝ こたえ 3

3

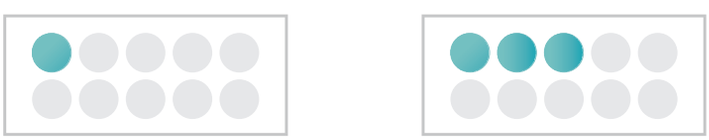

1 ＋ 3 ＝ こたえ 4

4

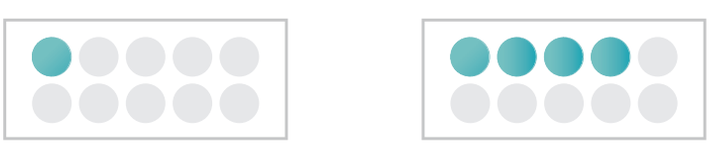

1 ＋ 4 ＝ こたえ 5

5

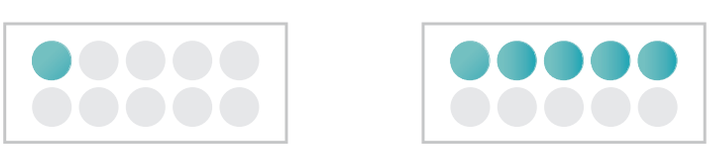

1 ＋ 5 ＝ こたえ 6

このプリントはウェブサイト（https://study.jitenon.jp/）から無料でダウンロードできます。©辞典オンライン

小一

さんすうもんだい

10までのたしざん

がつ　　にち

なまえ

たしざんを しましょう。

1

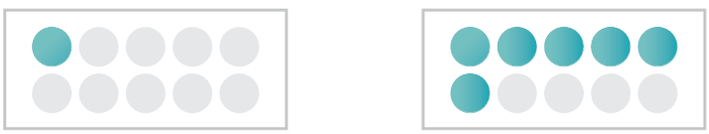

1 ＋ 6 ＝ こたえ 7

2

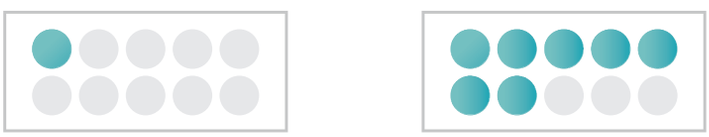

1 ＋ 7 ＝ こたえ 8

3

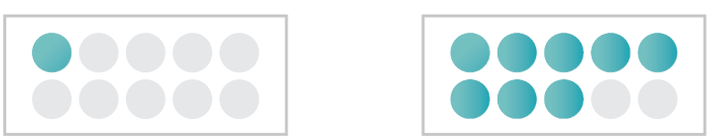

1 ＋ 8 ＝ こたえ 9

4

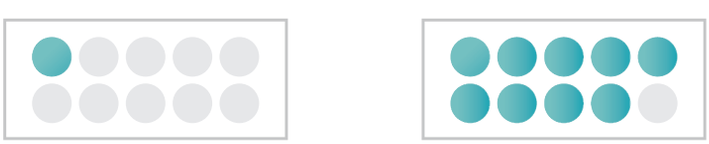

1 ＋ 9 ＝ こたえ 10

5

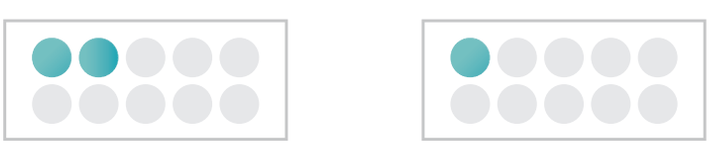

2 ＋ 1 ＝ こたえ 3

このプリントはウェブサイト（https://study.jitenon.jp/）から無料でダウンロードできます。©辞典オンライン

小一

さんすうもんだい

10までのたしざん

がつ　　にち

なまえ

たしざんを しましょう。

1

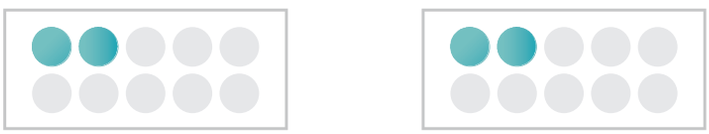

2 ＋ 2 ＝ こたえ 4

2

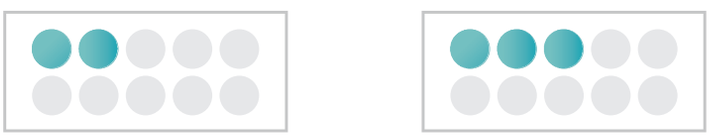

2 ＋ 3 ＝ こたえ 5

3

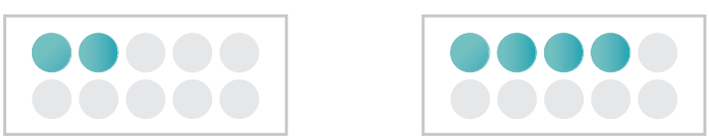

2 ＋ 4 ＝ こたえ 6

4

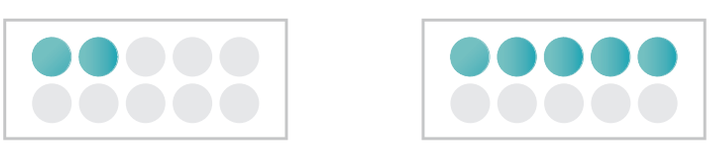

2 ＋ 5 ＝ こたえ 7

5

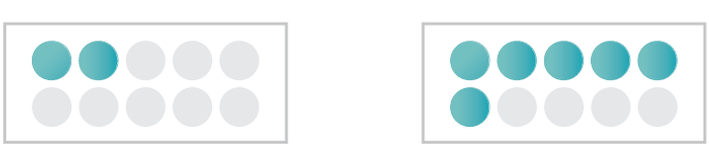

2 ＋ 6 ＝ こたえ 8

このプリントはウェブサイト（https://study.jitenon.jp/）から無料でダウンロードできます。©辞典オンライン

小一

さんすうもんだい

10までのたしざん

がつ　　にち

なまえ

たしざんを しましょう。

1

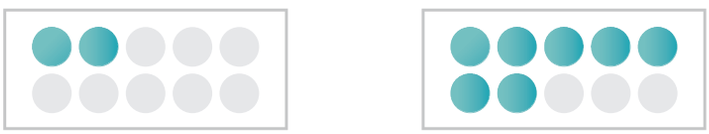

2 ＋ 7 ＝ こたえ 9

2

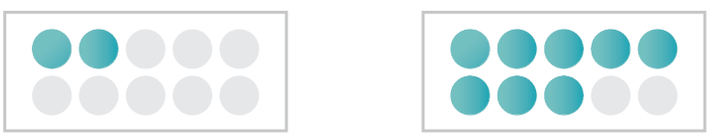

2 ＋ 8 ＝ こたえ 10

3

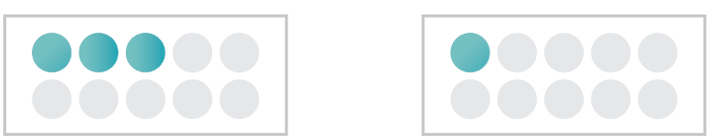

3 ＋ 1 ＝ こたえ 4

4

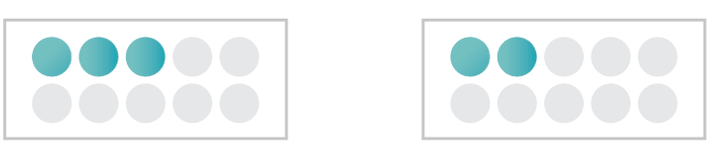

3 ＋ 2 ＝ こたえ 5

5

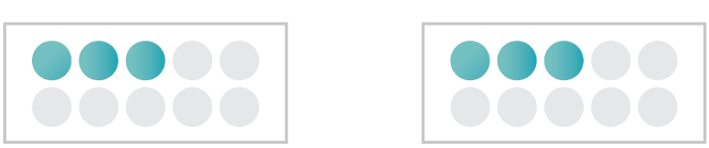

3 ＋ 3 ＝ こたえ 6

このプリントはウェブサイト（https://study.jitenon.jp/）から無料でダウンロードできます。©辞典オンライン

小一

さんすうもんだい

10までのたしざん

がつ　　にち

なまえ

たしざんを しましょう。

1

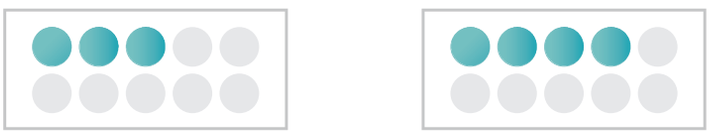

3 ＋ 4 ＝ こたえ 7

2

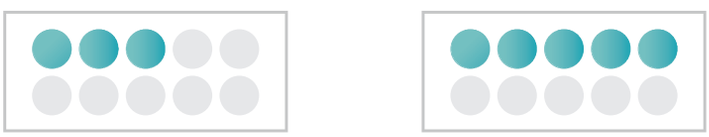

3 ＋ 5 ＝ こたえ 8

3

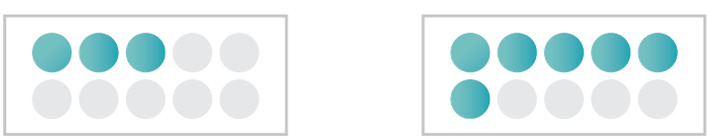

3 ＋ 6 ＝ こたえ 9

4

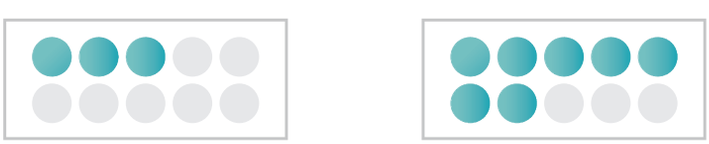

3 ＋ 7 ＝ こたえ 10

5

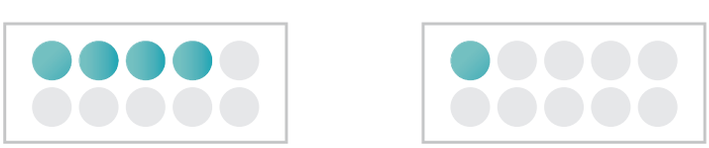

4 ＋ 1 ＝ こたえ 5

このプリントはウェブサイト（https://study.jitenon.jp/）から無料でダウンロードできます。©辞典オンライン

小一

さんすうもんだい

10までのたしざん

がつ　　にち

なまえ

たしざんを しましょう。

1

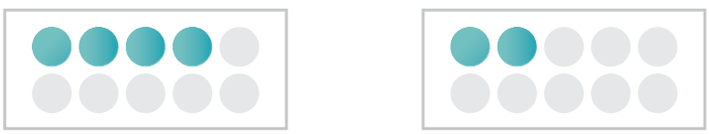

4 ＋ 2 ＝ こたえ 6

2

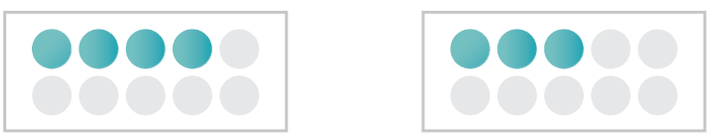

4 ＋ 3 ＝ こたえ 7

3

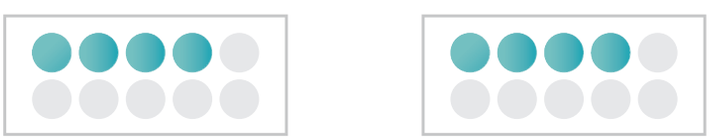

4 ＋ 4 ＝ こたえ 8

4

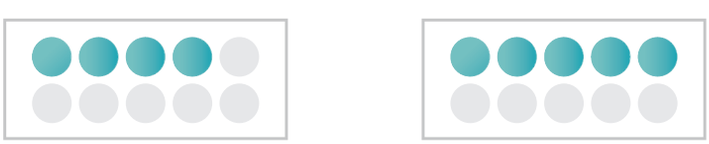

4 ＋ 5 ＝ こたえ 9

5

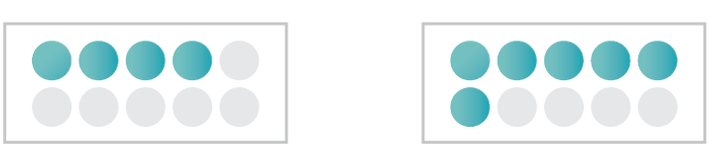

4 ＋ 6 ＝ こたえ 10

このプリントはウェブサイト（https://study.jitenon.jp/）から無料でダウンロードできます。©辞典オンライン

小一

さんすうもんだい

10までのたしざん

がつ　　にち

なまえ

たしざんを しましょう。

1

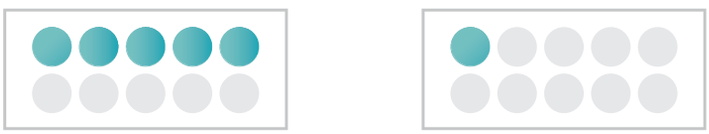

5 ＋ 1 ＝ こたえ 6

2

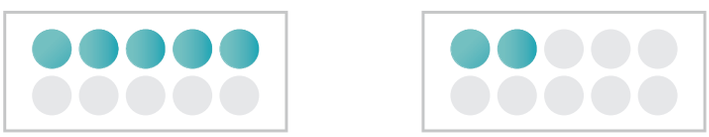

5 ＋ 2 ＝ こたえ 7

3

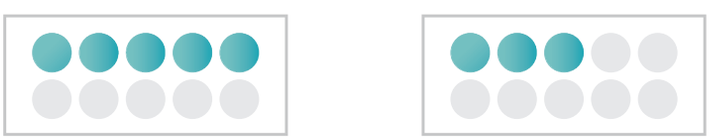

5 ＋ 3 ＝ こたえ 8

4

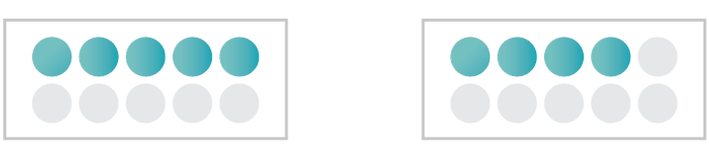

5 ＋ 4 ＝ こたえ 9

5

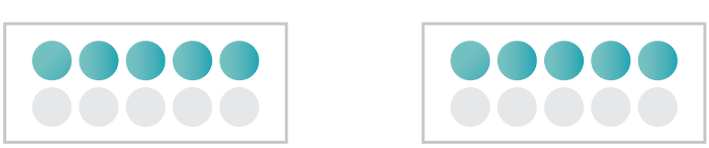

5 ＋ 5 ＝ こたえ 10

このプリントはウェブサイト（https://study.jitenon.jp/）から無料でダウンロードできます。©辞典オンライン

小一

さんすうもんだい

10までのたしざん

がつ　　にち

なまえ

たしざんを しましょう。

1

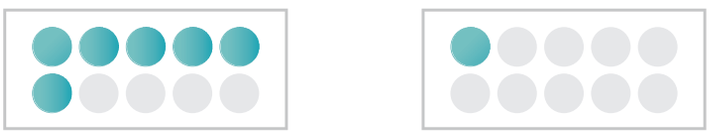

6 ＋ 1 ＝ こたえ 7

2

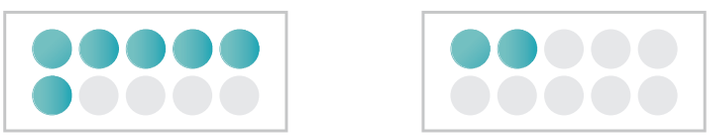

6 ＋ 2 ＝ こたえ 8

3

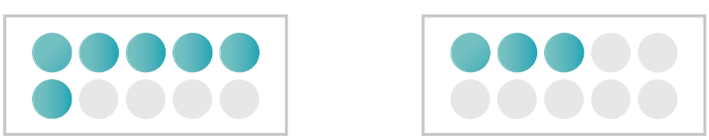

6 ＋ 3 ＝ こたえ 9

4

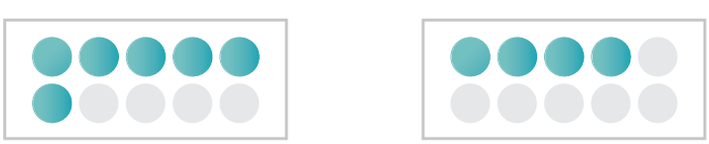

6 ＋ 4 ＝ こたえ 10

5

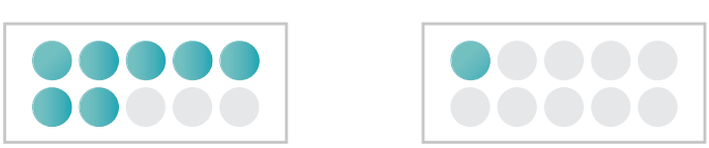

7 ＋ 1 ＝ こたえ 8

このプリントはウェブサイト（https://study.jitenon.jp/）から無料でダウンロードできます。©辞典オンライン

小一

さんすうもんだい

10までのたしざん

がつ　　にち

なまえ

たしざんを しましょう。

1

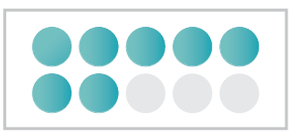

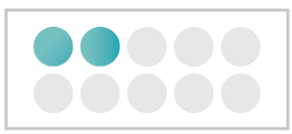

7 ＋ 2 ＝ こたえ 9

2

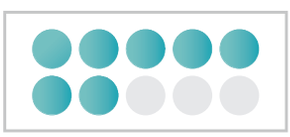

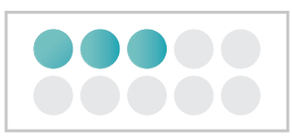

7 ＋ 3 ＝ こたえ 10

3

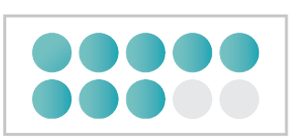

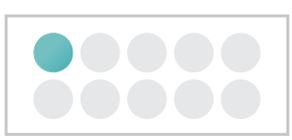

8 ＋ 1 ＝ こたえ 9

4

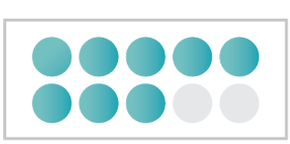

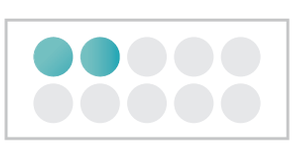

8 ＋ 2 ＝ こたえ 10

5

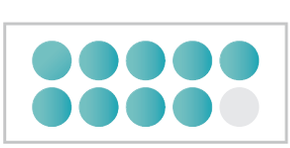

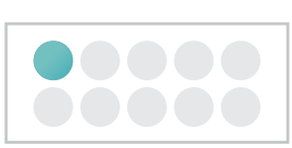

9 ＋ 1 ＝ こたえ 10

このプリントはウェブサイト（https://study.jitenon.jp/）から無料でダウンロードできます。©辞典オンライン