小一

さんすうもんだい

10までのひきざん

がつ　　にち

なまえ

ひきざんを しましょう。

1

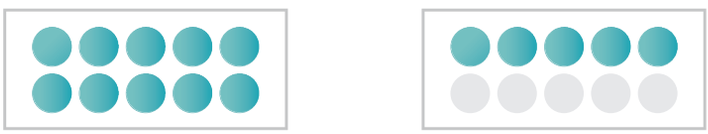

10 − 5 ＝ こたえ 5

2

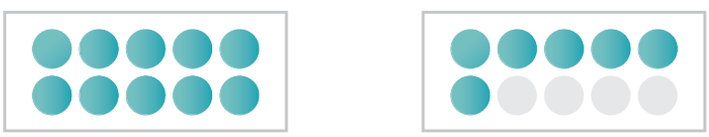

10 − 6 ＝ こたえ 4

3

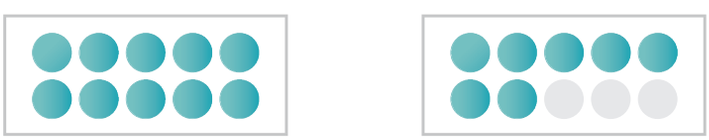

10 − 7 ＝ こたえ 3

4

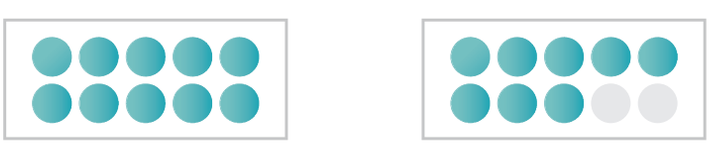

10 − 8 ＝ こたえ 2

5

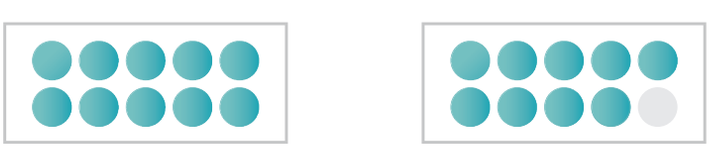

10 − 9 ＝ こたえ 1

このプリントはウェブサイト（https://study.jitenon.jp/）から無料でダウンロードできます。©辞典オンライン