小一

さんすうもんだい

なんじ なんじはん

がつ　　にち

なまえ

とけいを よみましょう。

1

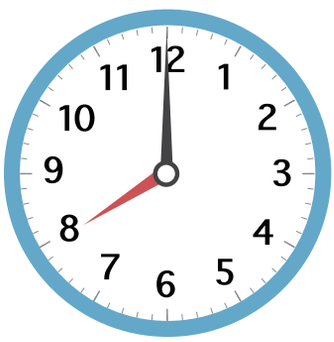

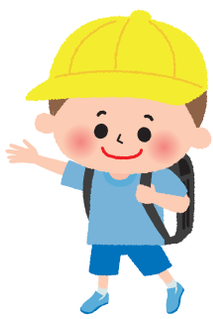

じ

2

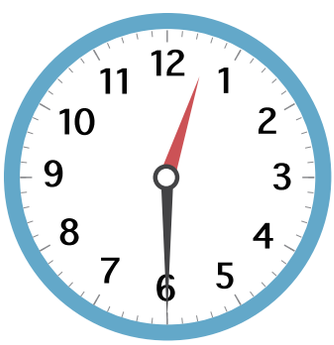

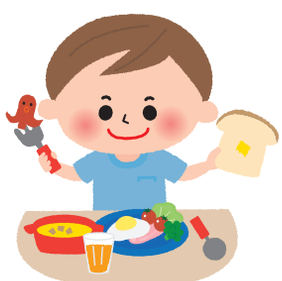

じはん

3

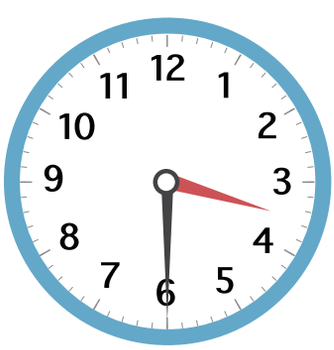

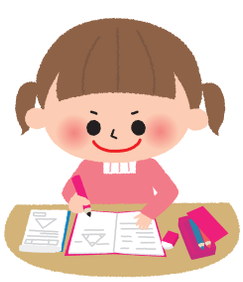

じはん

4

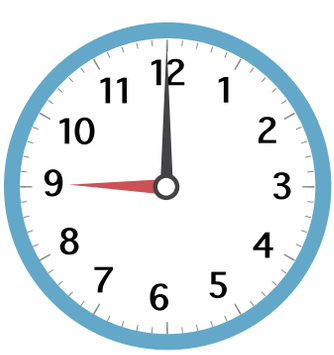

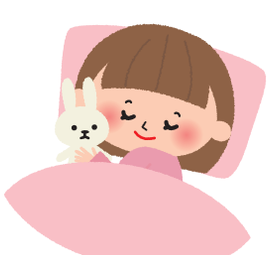

じ

このプリントはウェブサイト（https://study.jitenon.jp/）から無料でダウンロードできます。©辞典オンライン

小一

さんすうもんだい

なんじ なんじはん

がつ　　にち

なまえ

1 とけいの よみかたを ●—● で むすびましょう。

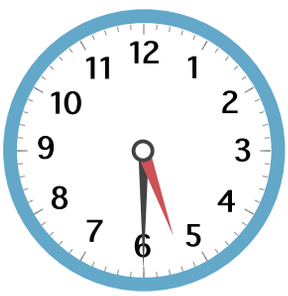

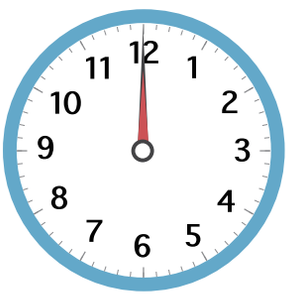

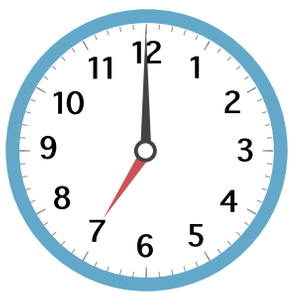

7じ

5じはん

12じ

2 11じ のとけいは あ、い の どちらでしょう。

あ

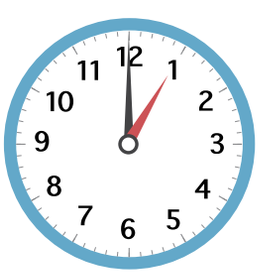

い

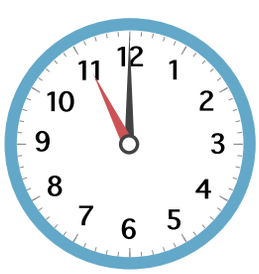

こたえ

3 9じはん のとけいは あ、い の どちらでしょう。

あ

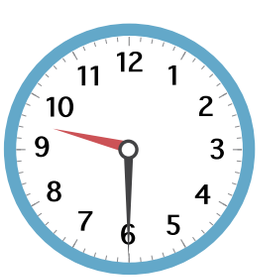

い

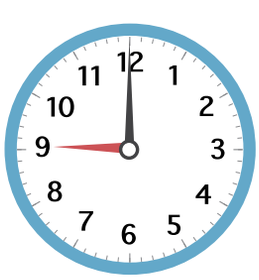

こたえ

このプリントはウェブサイト（https://study.jitenon.jp/）から無料でダウンロードできます。©辞典オンライン

小一

さんすうもんだい

なんじ なんじはん

がつ　　にち

なまえ

とけいを よみましょう。

1

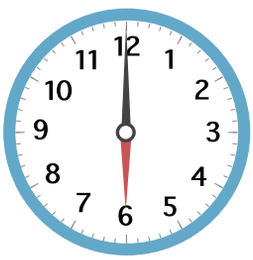

2

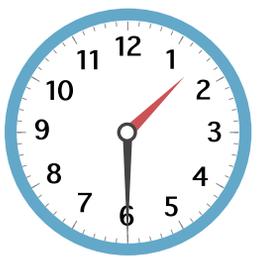

3

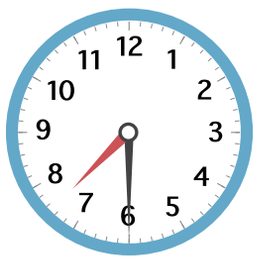

4

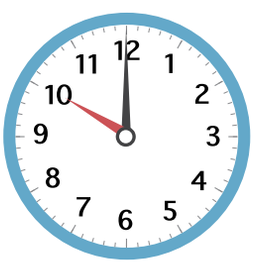

5

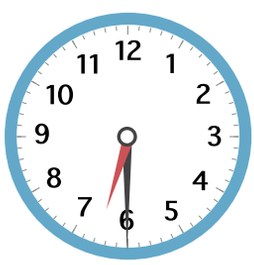

6

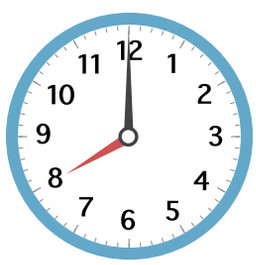

7

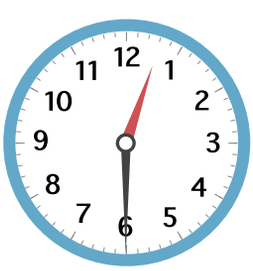

8

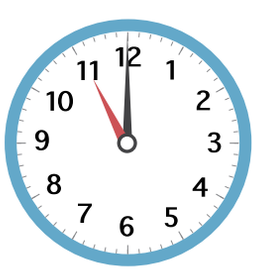

9

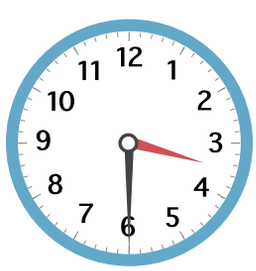

このプリントはウェブサイト（https://study.jitenon.jp/）から無料でダウンロードできます。©辞典オンライン

小一

さんすうもんだい

なんじ なんじはん

がつ　　にち

なまえ

とけいの ながい はりを かきましょう。

1 7じ

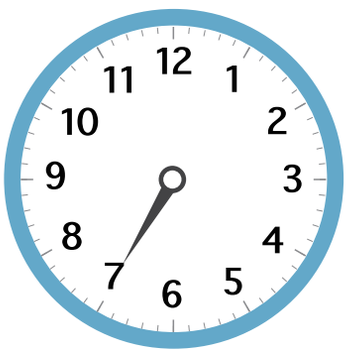

2 3じ

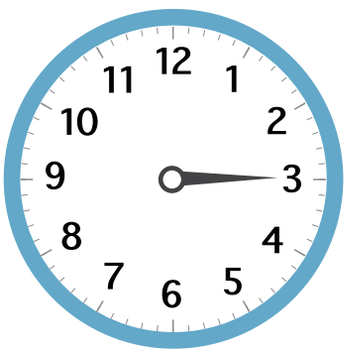

3

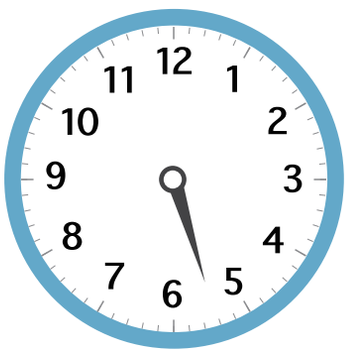

5じはん

4

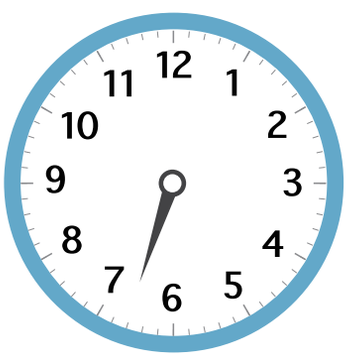

6じはん

5 12じ

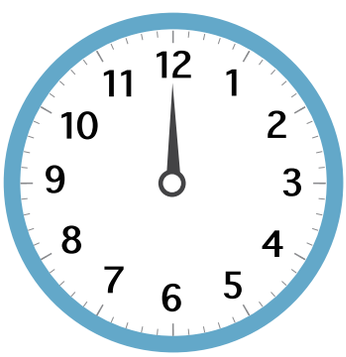

6

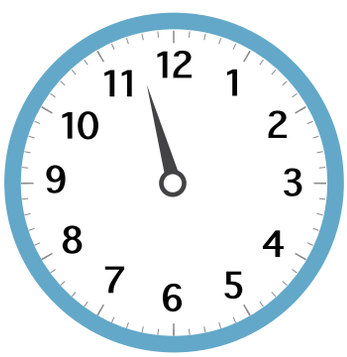

11じはん

7

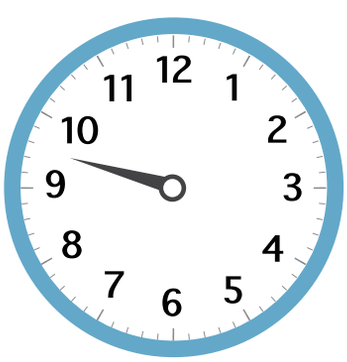

9じはん

8 4じ

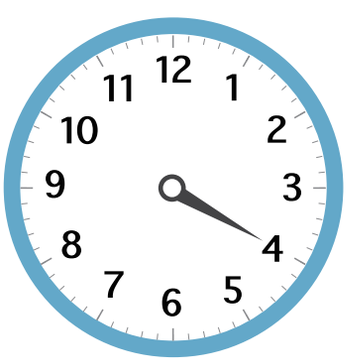

9

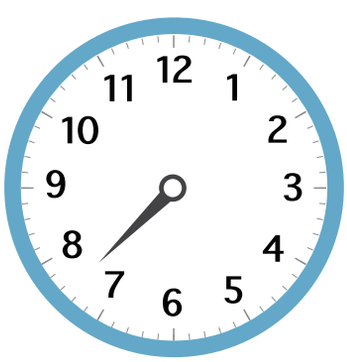

7じはん

このプリントはウェブサイト（https://study.jitenon.jp/）から無料でダウンロードできます。©辞典オンライン

小一

さんすうもんだい

なんじ なんじはん

がつ　　にち

なまえ

1 とけいの はりを かきましょう。

① 5じ

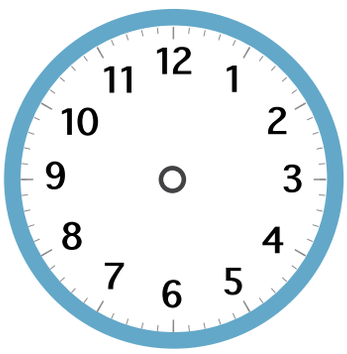

② 2じ

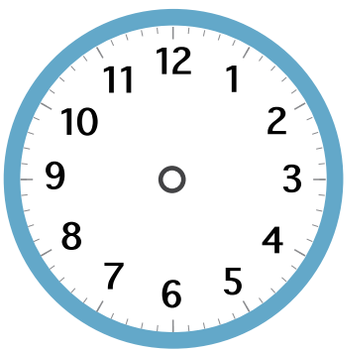

③ 6じ

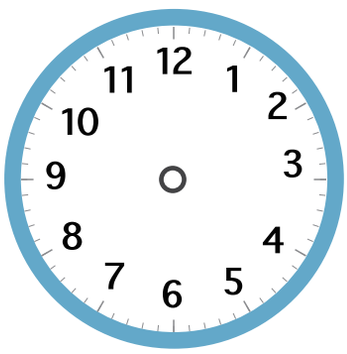

④ 8じ

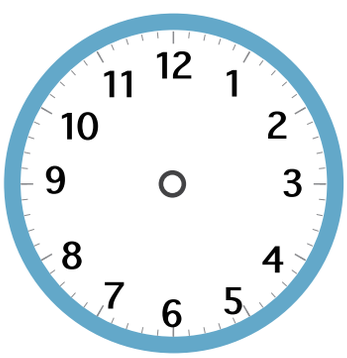

⑤ 9じ

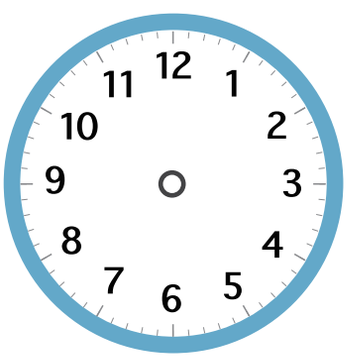

⑥ 12じ

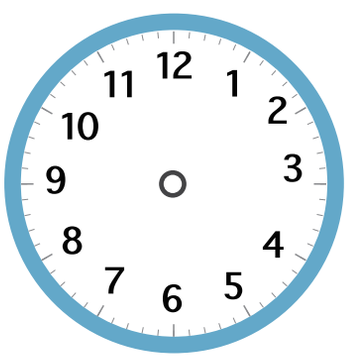

2 とけいの ながい はりを かきましょう。

①

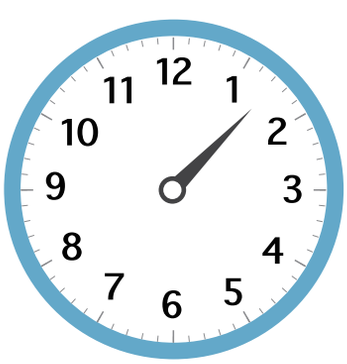

1じはん

②

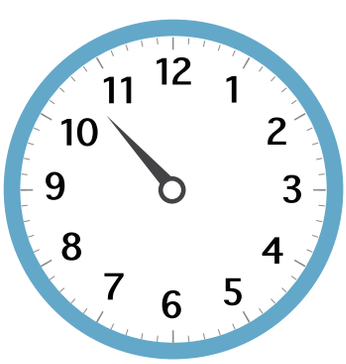

10じはん

③

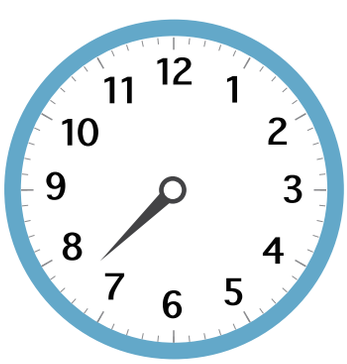

7じはん

このプリントはウェブサイト（https://study.jitenon.jp/）から無料でダウンロードできます。©辞典オンライン

小一

さんすうもんだい

なんじ なんぷん

がつ　　にち

なまえ

とけいを よんで なんじ なんぷんか かきましょう。

1

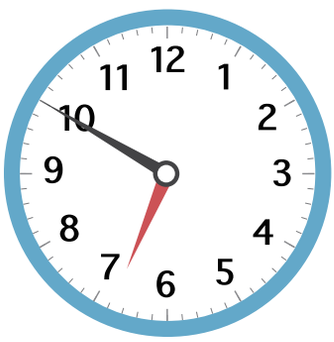

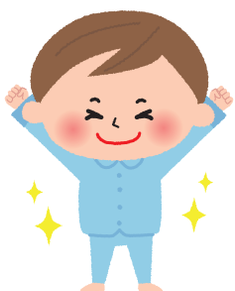

2

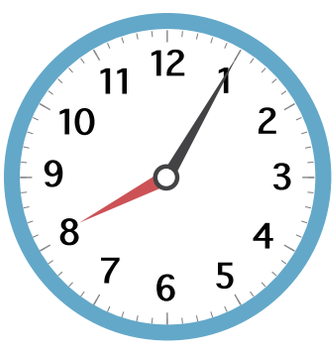

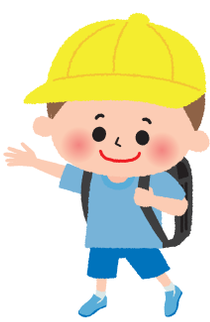

3

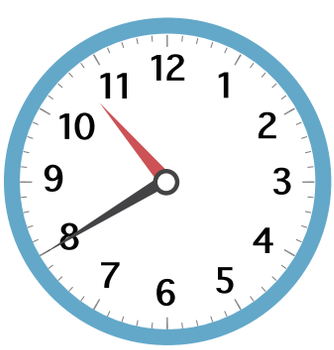

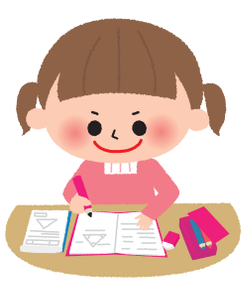

4

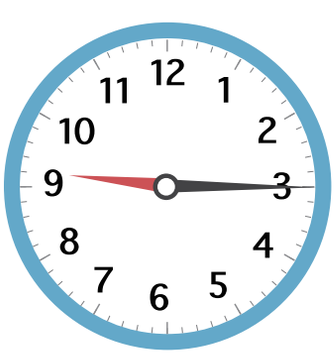

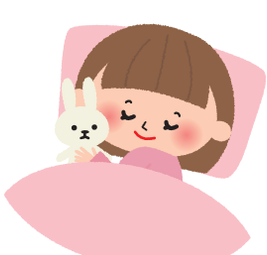

このプリントはウェブサイト（https://study.jitenon.jp/）から無料でダウンロードできます。©辞典オンライン

小一

さんすうもんだい

なんじ なんぷん

がつ　　にち

なまえ

1 とけいの よみかたを ●—● で むすびましょう。

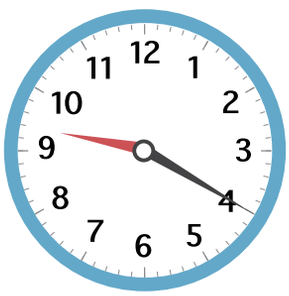

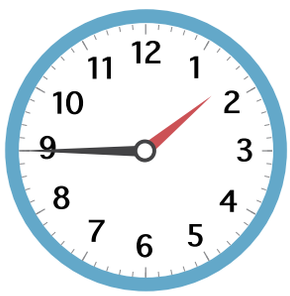

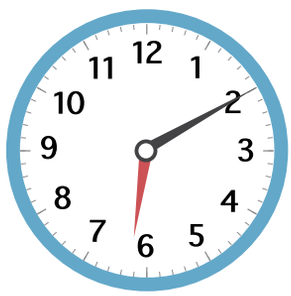

1じ45ふん

6じ10ぷん

9じ20ぷん

2 8じ 35ふん のとけいは あ、い の どちらでしょう。

あ

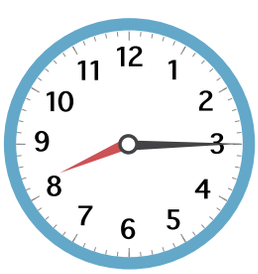

い

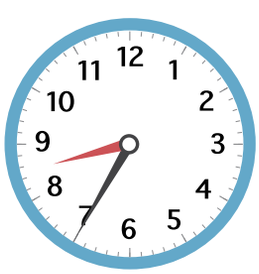

こたえ

3 11じ 55ふん のとけいは あ、い の どちらでしょう。

あ

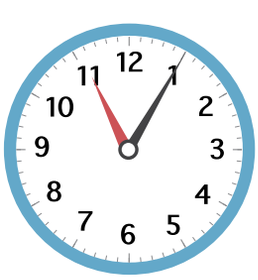

い

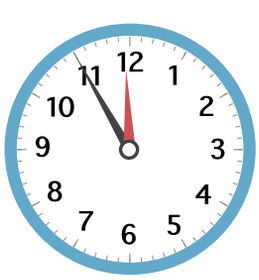

こたえ

このプリントはウェブサイト（https://study.jitenon.jp/）から無料でダウンロードできます。©辞典オンライン

小一

さんすうもんだい

なんじ なんぷん

がつ　　にち

なまえ

とけいを よみましょう。

1

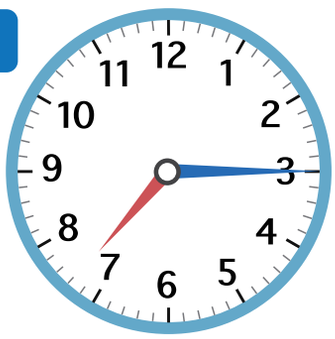

2

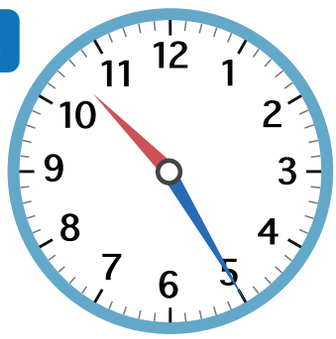

3

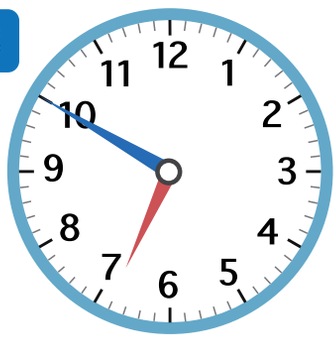

4

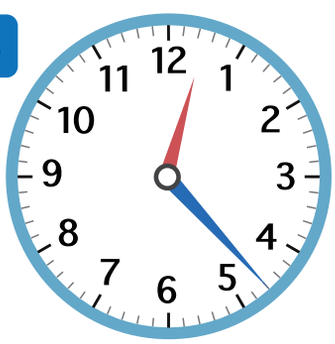

5

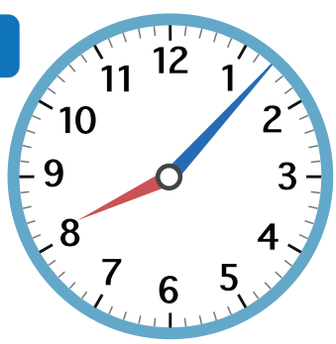

6

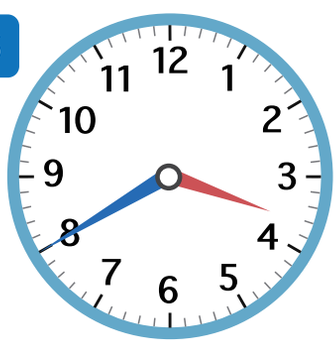

7

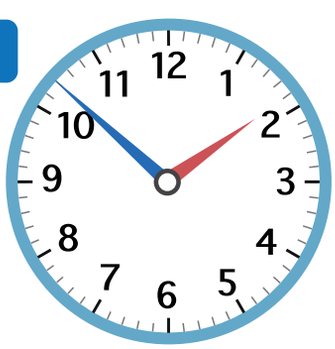

8

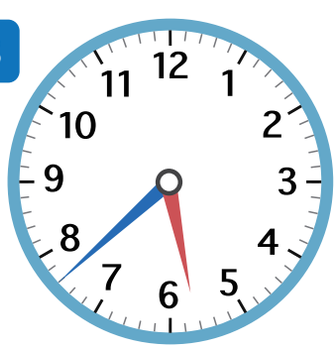

9

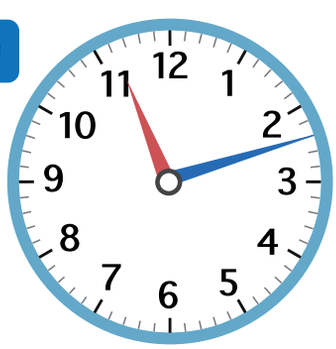

このプリントはウェブサイト（https://study.jitenon.jp/）から無料でダウンロードできます。©辞典オンライン

小一

さんすうもんだい

なんじ なんぷん

がつ　　にち

なまえ

とけいの ながい はりを かきましょう。

1

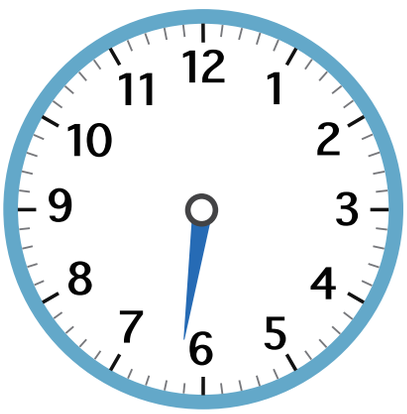

6じ 10ぷん

2

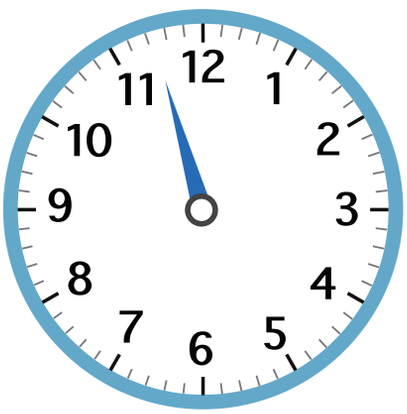

11じ 25ふん

3

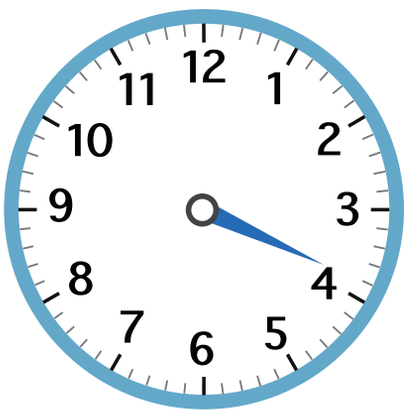

3じ 50ぷん

4

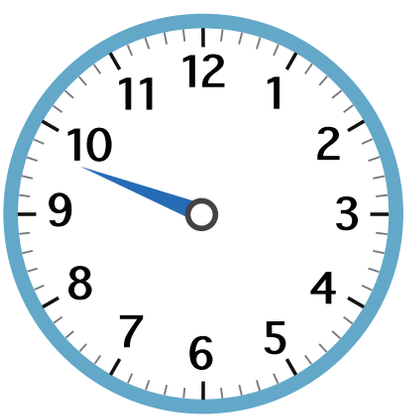

9じ 45ふん

5

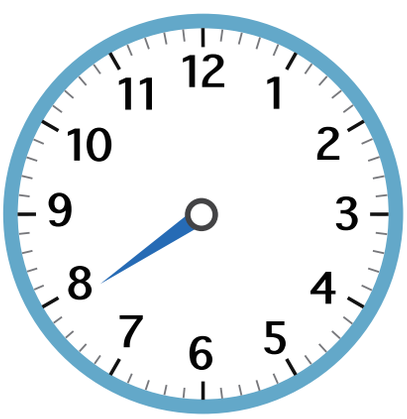

7じ 57ふん

6

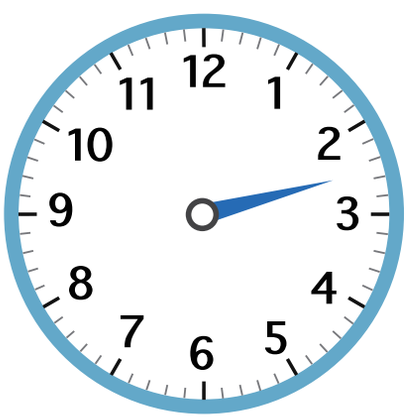

2じ 28ぷん

7

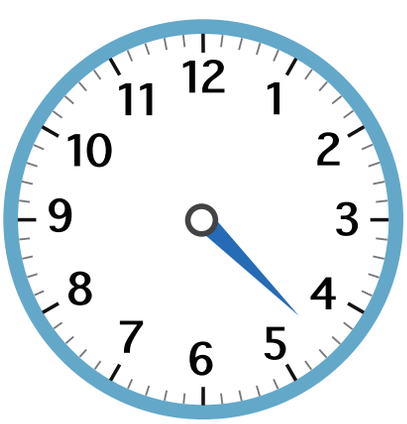

4じ 33ぷん

8

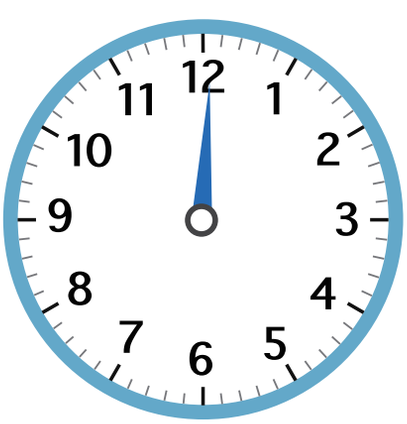

12じ 6ぷん

9

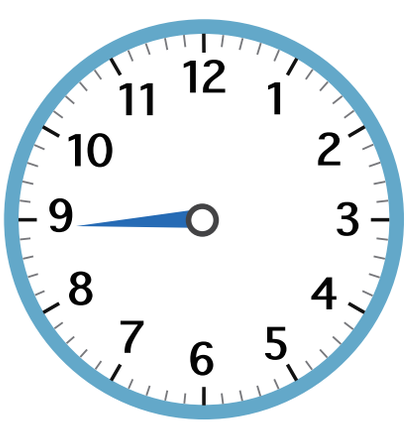

8じ 54ぷん

このプリントはウェブサイト（https://study.jitenon.jp/）から無料でダウンロードできます。©辞典オンライン