小一

さんすうもんだい

10までのたしざん

がつ　　にち

なまえ

たしざんを しましょう。

1

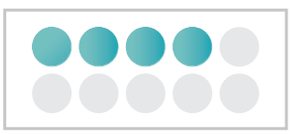

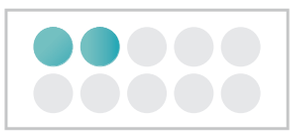

4 ＋ 2 ＝ こたえ

2

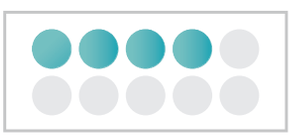

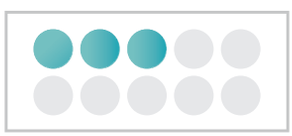

4 ＋ 3 ＝ こたえ

3

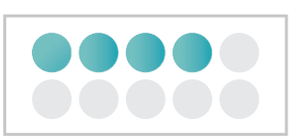

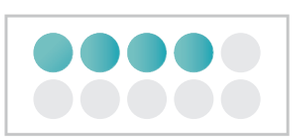

4 ＋ 4 ＝ こたえ

4

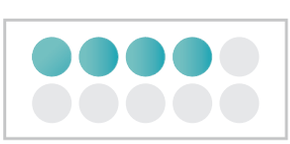

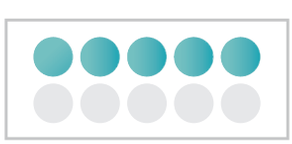

4 ＋ 5 ＝ こたえ

5

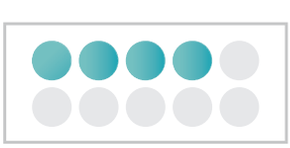

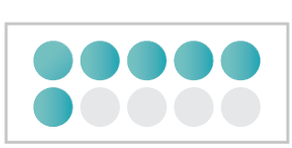

4 ＋ 6 ＝ こたえ

このプリントはウェブサイト（https://study.jitenon.jp/）から無料でダウンロードできます。©辞典オンライン